Name: _____ Date: _____

PHYS 201 – Pre-Lab #1

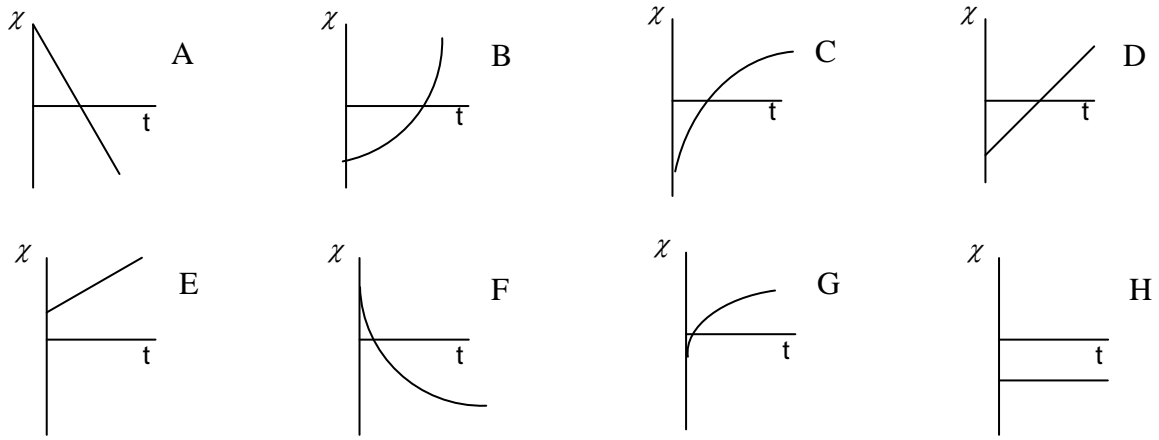

Match these position versus time (x vs t) grids with an appropriate description of the motion (below). More than one description may fit a position time grid and vice versa. One/more descriptions may not be used at all. Explain each association.

(1) an object is moving forward along a straight line.
(2) an object is moving backward along a straight line.
(3) an object is moving faster gradually(accelerating).
(4) an object is moving slower gradually (braking).
(5) None of above

A & _____ Explain

B & _____ Explain

C & _____ Explain

D & _____ Explain

E & _____ Explain

F & _____ Explain

G & _____ Explain

H & _____ Explain