Name: _____ Date: _____

PHYS 220 – Pre-Lab #1

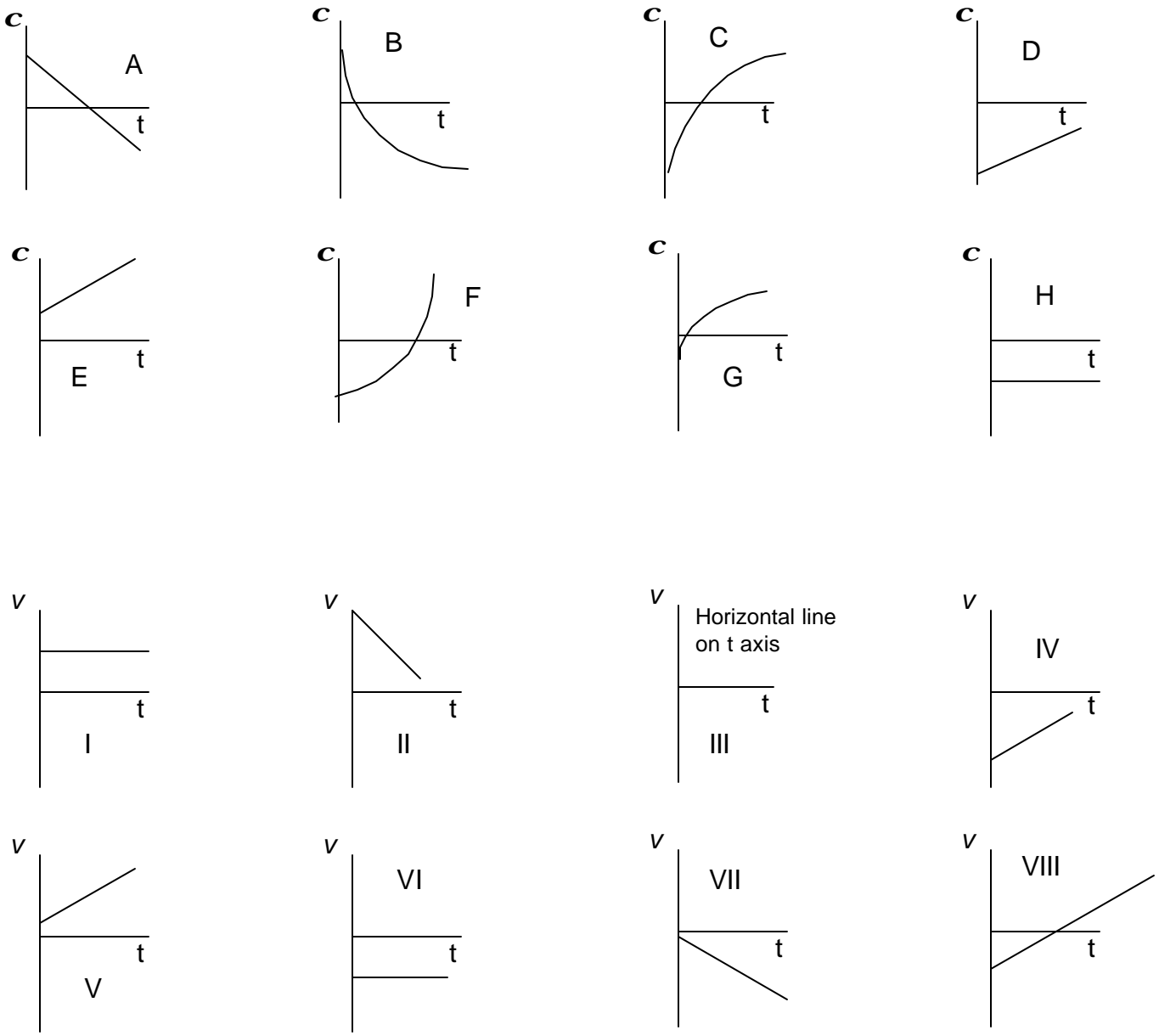

Match these position versus time (x vs t) graphs, in the top two rows, with an appropriate velocity versus time (v vs t) graph(s) from the bottom two rows. More than one velocity-time graph may fit a position-time graph and vice versa. Explain each association.

A & _____ Explain

B & _____ Explain

(over)

C & _____ Explain

D & _____ Explain

E & _____ Explain

F & _____ Explain

G & _____ Explain

H & _____ Explain